1.

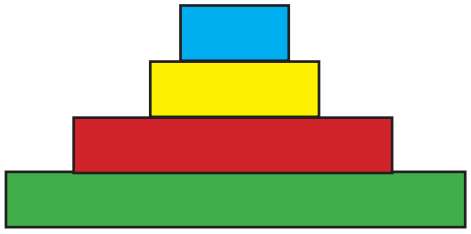

Yukarıdaki şeklin kuş bakışı görünüşü aşağıdakilerden hangisidir?

A. 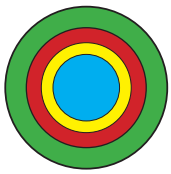

B. 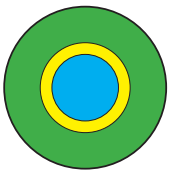

C. 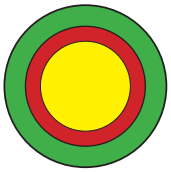

2.

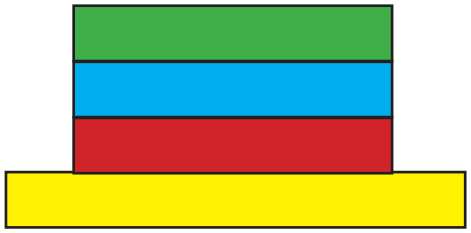

Yukarıdaki şeklin kuş bakışı görünüşü aşağıdakilerden hangisidir?

A. 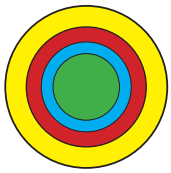

B. 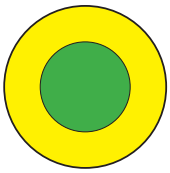

C. 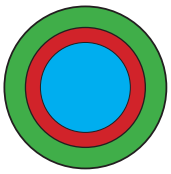

3.

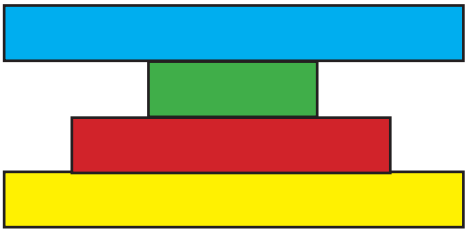

Yukarıdaki şeklin kuş bakışı görünüşü aşağıdakilerden hangisidir?

A. 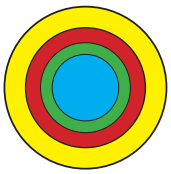

B. 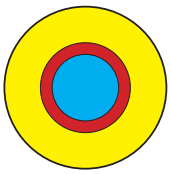

C. 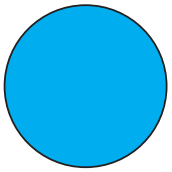

4.

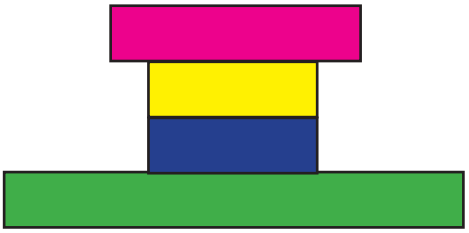

Yukarıdaki şeklin kuş bakışı görünüşü aşağıdakilerden hangisidir?

A. 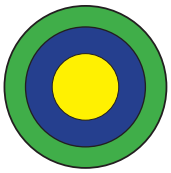

B. 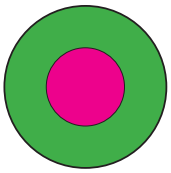

C. 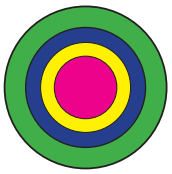

5.

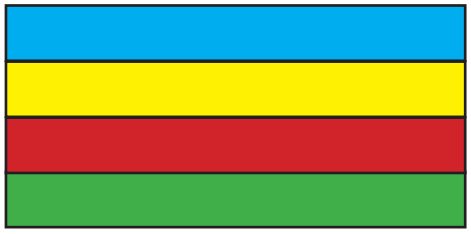

Yukarıdaki şeklin kuş bakışı görünüşü aşağıdakilerden hangisidir?

A. 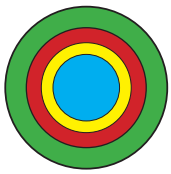

B. 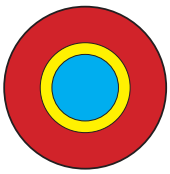

C. 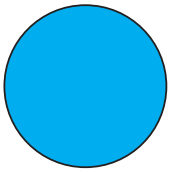

6.

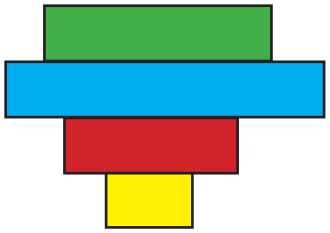

Yukarıdaki şeklin kuş bakışı görünüşü aşağıdakilerden hangisidir?

A. 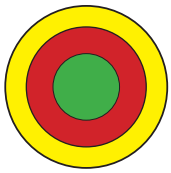

B. 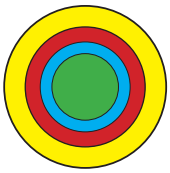

C. 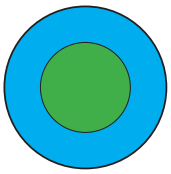

7.

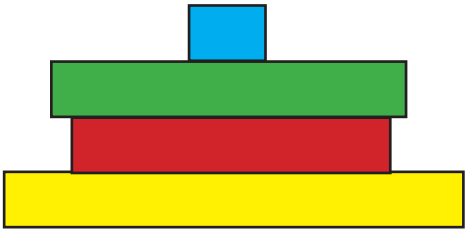

Yukarıdaki şeklin kuş bakışı görünüşü aşağıdakilerden hangisidir?

A. 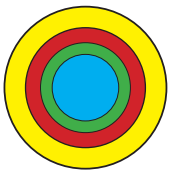

B. 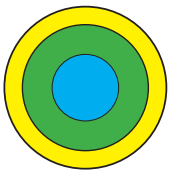

C. 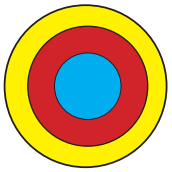

8.

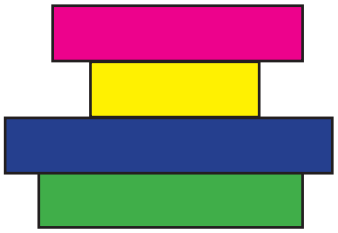

Yukarıdaki şeklin kuş bakışı görünüşü aşağıdakilerden hangisidir?

A. 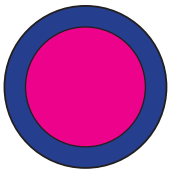

B. 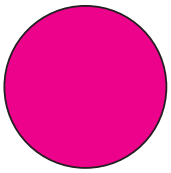

C. 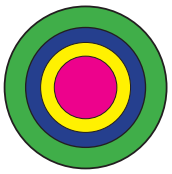