Aşağıdaki sayılarda altı çizili rakamın basamak değerini yazalım.

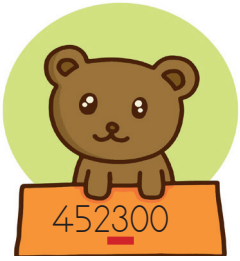

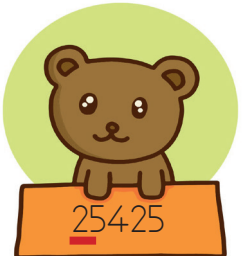

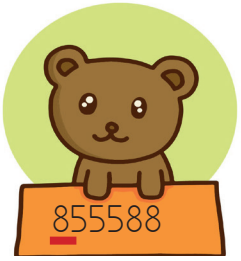

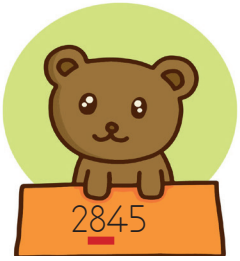

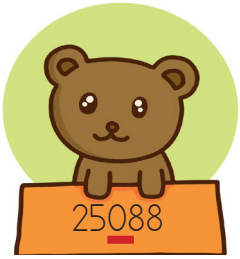

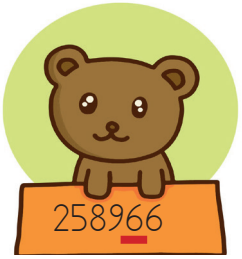

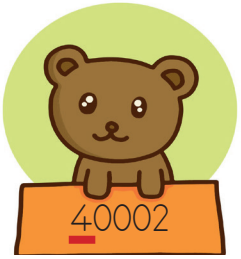

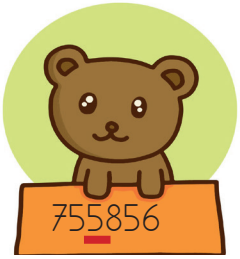

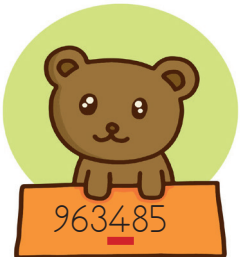

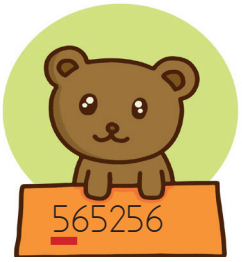

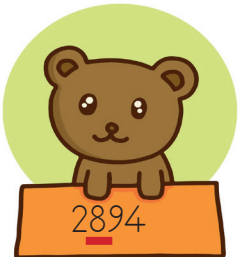

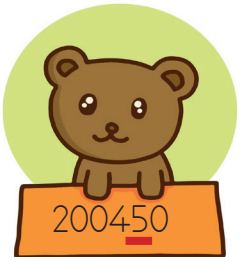

Aşağıdaki sayıların basamak değerlerini yazalım.

565206

245048

452254

789625

989787

120005

Abaküste gösterilen sayıları ve okunuşlarını yazalım.

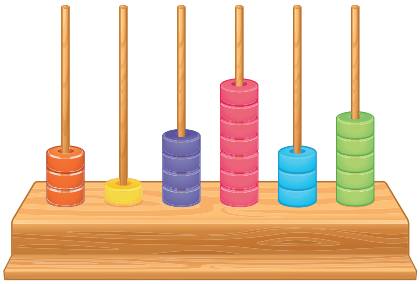

.....

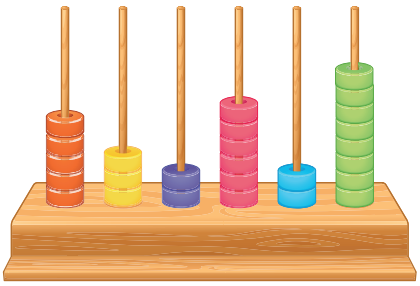

.....

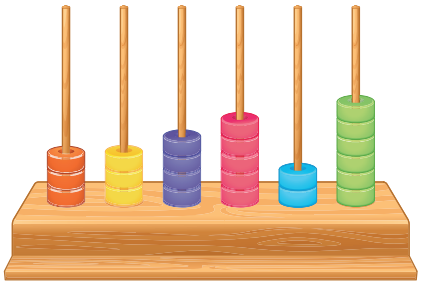

.....

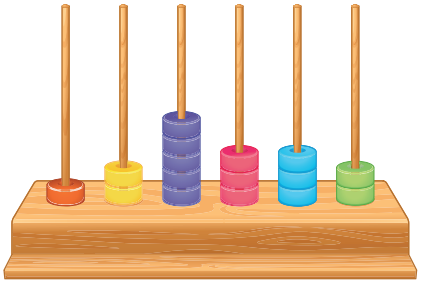

.....

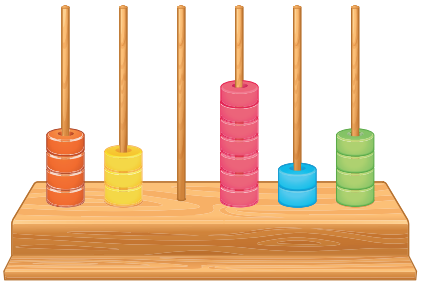

.....

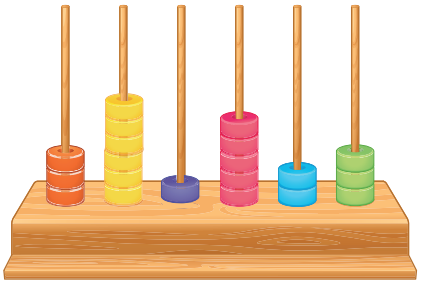

.....

Aşağıda gösterilen sayıları abaküste gösterelim.

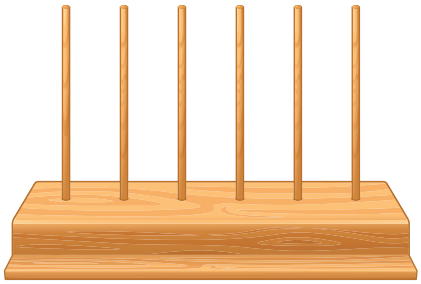

3 2 6 5 3 1

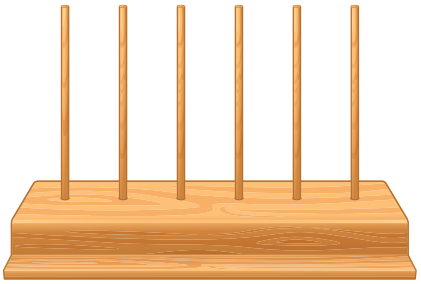

8 1 0 5 0 7

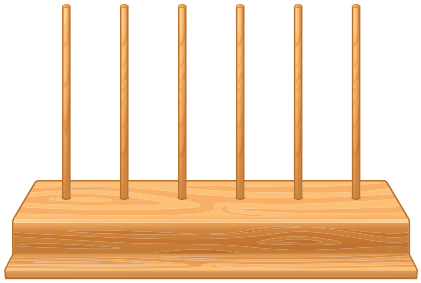

6 1 5 5 9 2

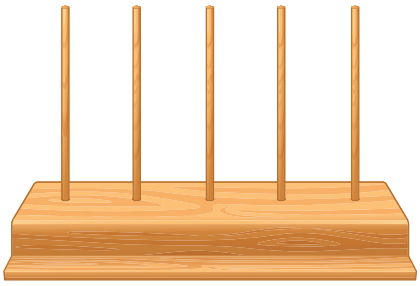

2 0 8 6 4

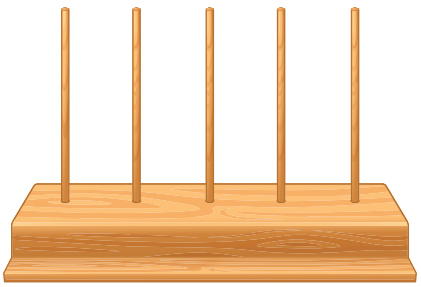

5 4 7 5 8

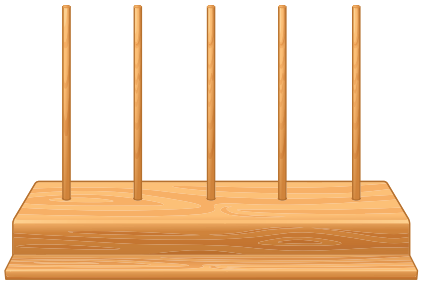

1 3 7 0 4

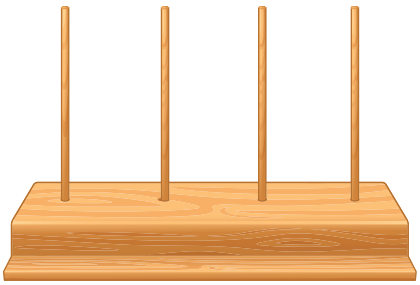

8 6 5 3

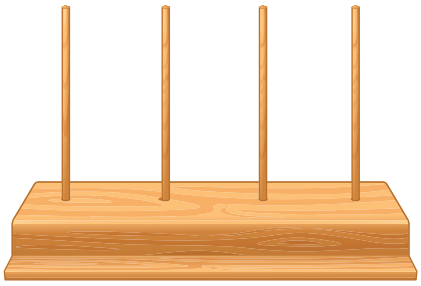

6 2 0 5

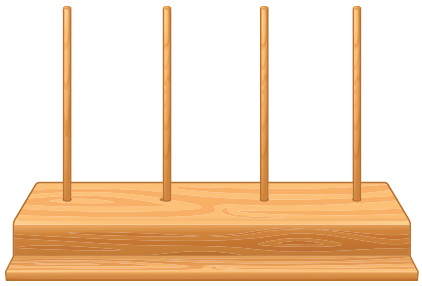

2 9 8 1