Aşağıdaki şekillerden iki eş parçaya ayrılmış olanları örnekteki gibi boyayalım.

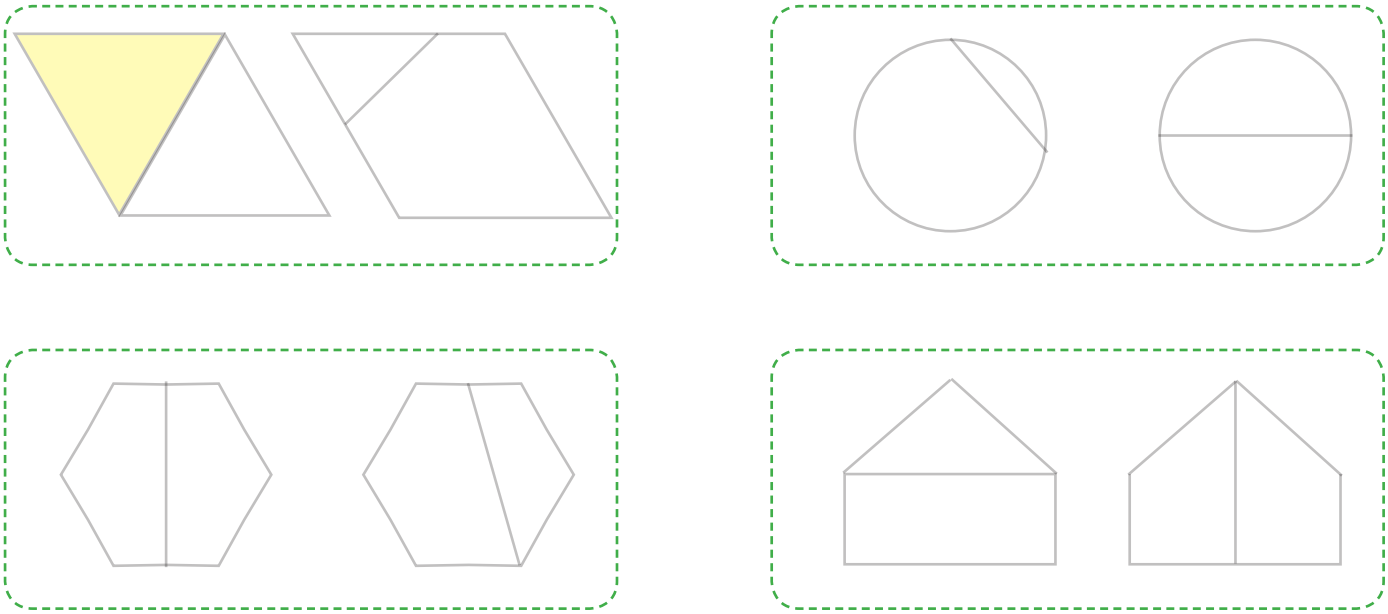

Aşağıda her satırda baştaki şeklin yarısını bulalım. Çember içine alalım.

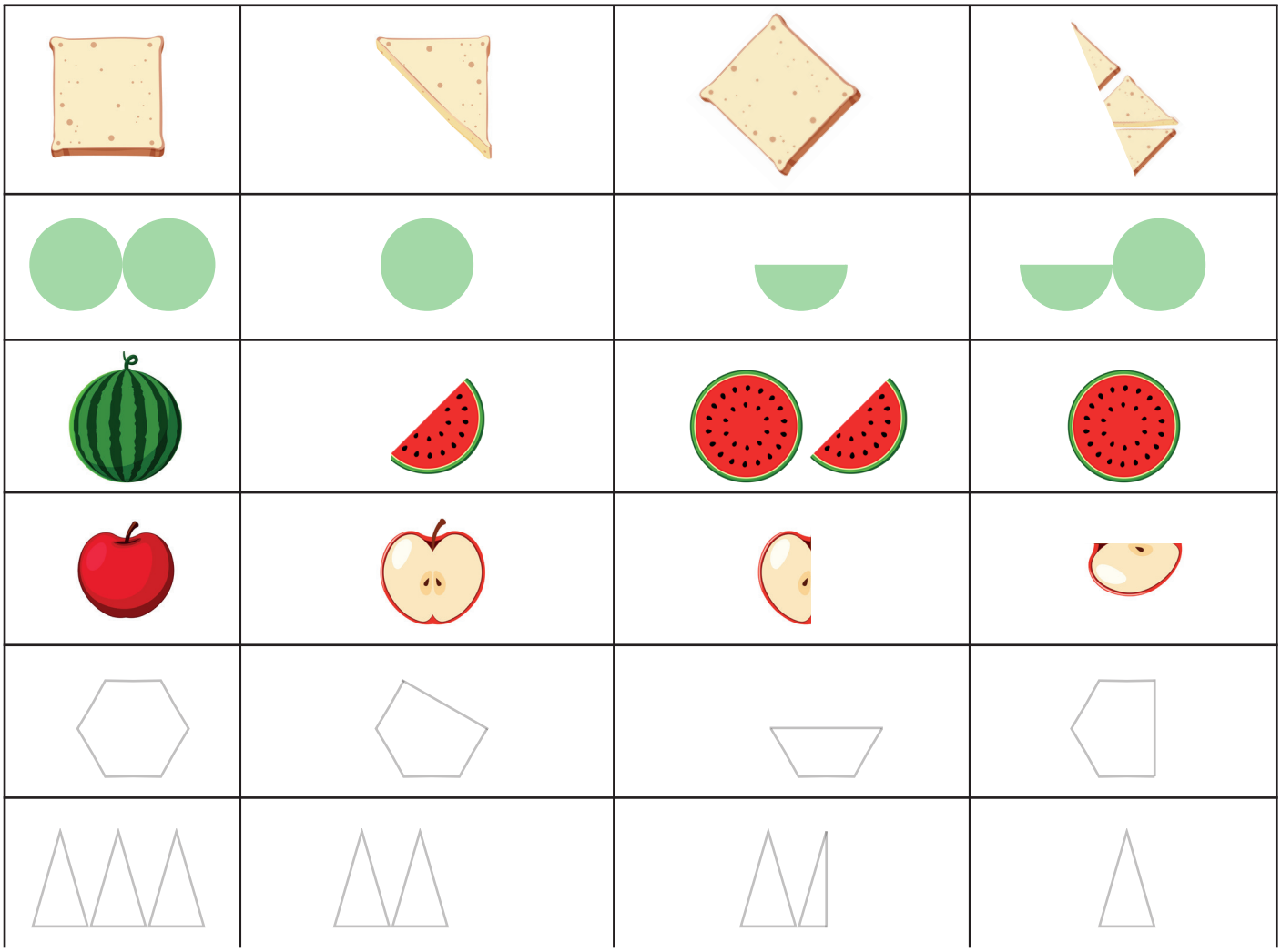

Aşağıda verilen bütün olan nesnelerden kaç yarım elde ederiz? Yazalım.

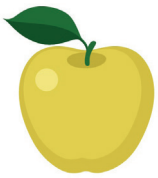

.... yarım eder

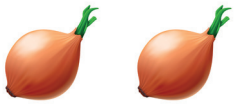

.... yarım eder

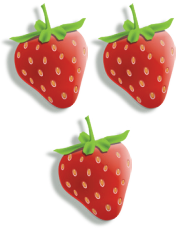

.... yarım eder

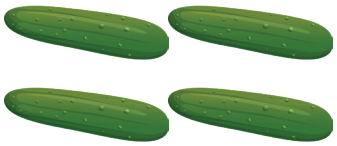

.... yarım eder

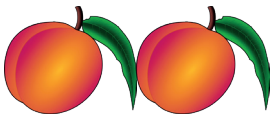

.... yarım eder

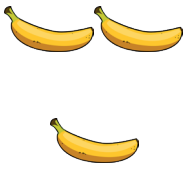

.... yarım eder

Aşağıda verilen yarım olan nesnelerden kaç bütün elde ederiz? Yazalım.

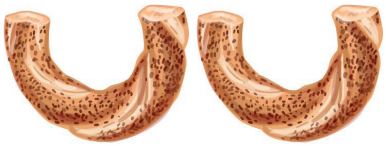

.... bütün eder

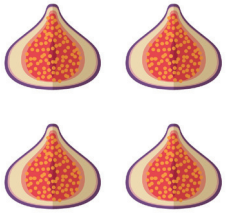

.... bütün eder

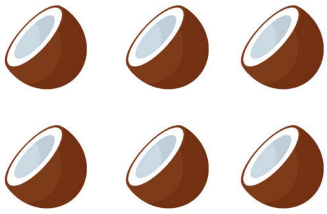

.... bütün eder

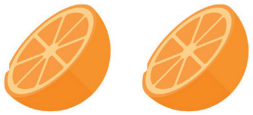

.... bütün eder

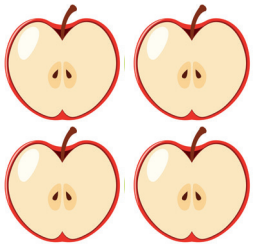

.... bütün eder

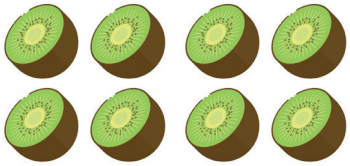

.... bütün eder